# Area

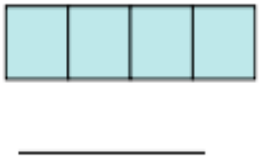

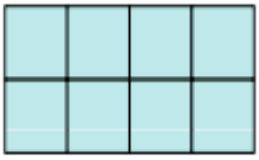

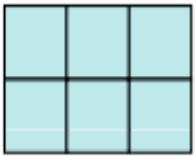

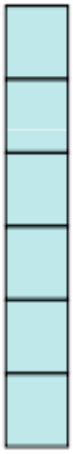

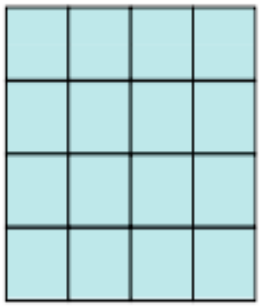

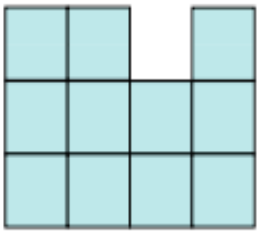

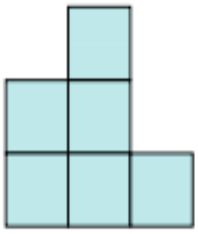

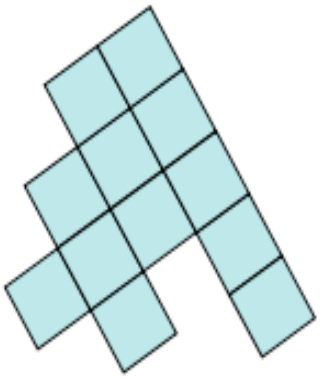

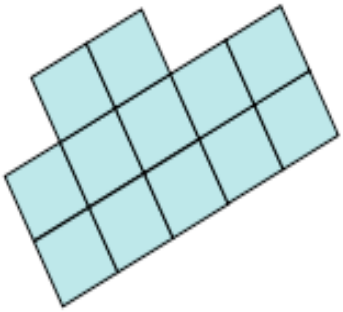

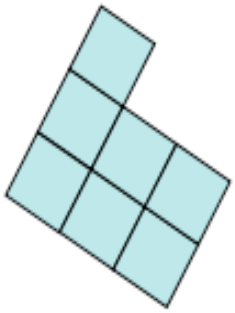

Calculate the area of these shapes by counting the squares.